VAAP

Virginia Alternate Assessment Program

Practice Items

High School

Science

Examiner's Copy
and
Student Materials

Virginia Department of Education

Copyright © 2022 by the Commonwealth of Virginia, Virginia Department of Education, P.O. Box 2120, Richmond, Virginia 23218-2120. All rights reserved. Except as permitted by law, this material may not be reproduced or used in any form or by any means, electronic or mechanical, including photocopying or recording, or by any information storage or retrieval system, without written permission from the copyright owner. Send all written requests to the Virginia Department of Education at the above address or by email to: Student_Assessment@doe.virginia.gov.

Printed in the United States of America.

Item 1

Option:

Here is a tree. (Point to student materials.) Which is part of many trees? hand, wings, or leaf

A	*B*	*C*	*Student Response*
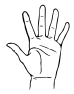 hand	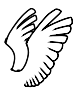 wings	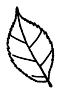 leaf	

Item 2

Option:

Here is a flower. (Point to student materials.) During photosynthesis, plants use light, air, and water to make food and grow. What will happen if the plant does not get any sunlight and water? stay the same, grow more flowers, or wilt and die

A	*B*	*C*	*Student Response*
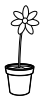 stay the same	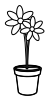 grow more flowers	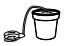 wilt and die	

Item 3

Option:

This is a kitten. (Point to student materials.) Which are the parents of this kitten? mice, dogs, or cats

A	*B*	*C*	*Student Response*
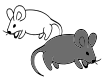 mice	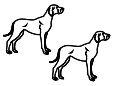 dogs	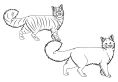 cats	

Item 4

Option:

This is a rabbit. (Point to student materials.) Where does the rabbit get energy to grow? car, carrot, or book

A	*B*	*C*	*Student Response*
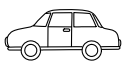 car	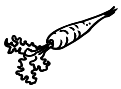 carrot	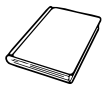 book	

Item 5

Option:

Here is a flower with its parts labeled. (Point to student materials.) Which part of the flower attracts bees? petals, stem, or roots

A	*B*	*C*	*Student Response*
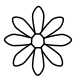 petals	stem	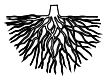 roots	

Item 6

Option:

Here is a food chain showing that snakes eat grasshoppers that live in grassy fields. (Point to student materials.) What would happen to the number of grasshoppers if there is no grass? the same number of grasshoppers, more grasshoppers, or fewer grasshoppers

A	*B*	*C*	*Student Response*
same	more	fewer	

Item 7

Option:

Here is a girl. (Point to student materials.) How does the girl get the oxygen she needs to survive? sleeping, breathing, or reading

A	*B*	*C*	*Student Response*
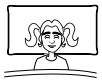 sleeping	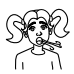 breathing	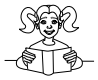 reading	

Item 8

Option:

Here is a squirrel. (Point to student materials.) Which animal competes with the squirrel for nuts and other food? mouse, snake, or fish

A	*B*	*C*	*Student Response*
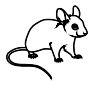 mouse	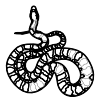 snake	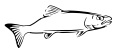 fish	

Item 9

Option:

Kayla is sick with a cough. (Point to student materials.) What should Kayla do to feel better and protect others? stay home and rest, go to school, or play outside

A	*B*	*C*	*Student Response*
stay home and rest	go to school	play outside	

Item 10

Option:

Here is a rabbit. (Point to student materials.) Which trait helps the rabbit hear predators when they come near? feet, tail, or ears

A	*B*	*C*	*Student Response*
feet	tail	ears	

Item 11

Option:

Here is an owl hunting mice. (Point to student materials.) Owls hunt and eat mice to survive. What would happen to the number of mice if there were no owls hunting them? the same number of mice, fewer mice, or more mice

A	*B*	*C*	*Student Response*
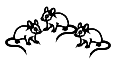 same	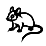 fewer	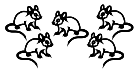 more	

Item 12

Option:

Here is a cheetah, tiger, and wolf. (Point to student materials.) Which trait do these predators share that helps them kill and eat their prey? sharp teeth, long tails, or warm fur

A	*B*	*C*	*Student Response*
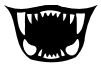 sharp teeth	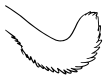 long tails	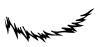 warm fur	

VAAPPT11S21009_3

Item 1

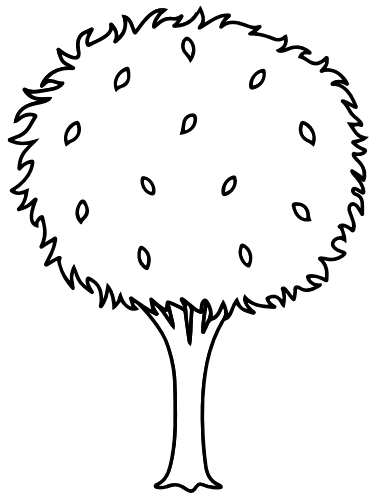

Which is part of many trees?

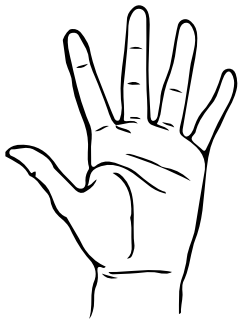

hand

A

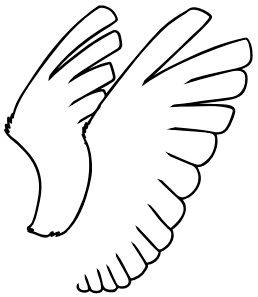

wings

B

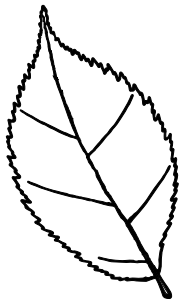

leaf

C

VAAPPT11S21010_3

Item 2

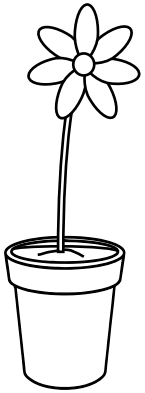

During photosynthesis, plants use light, air, and water to make food and grow. What will happen if the plant does not get any sunlight and water?

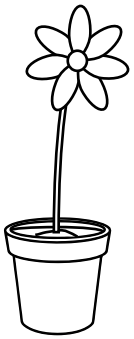

stay the same

A

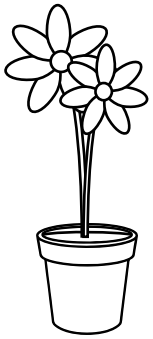

grow more flowers

B

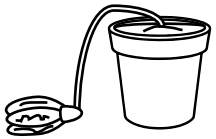

wilt and die

C

VAAPPT11S21005_3

Item 3

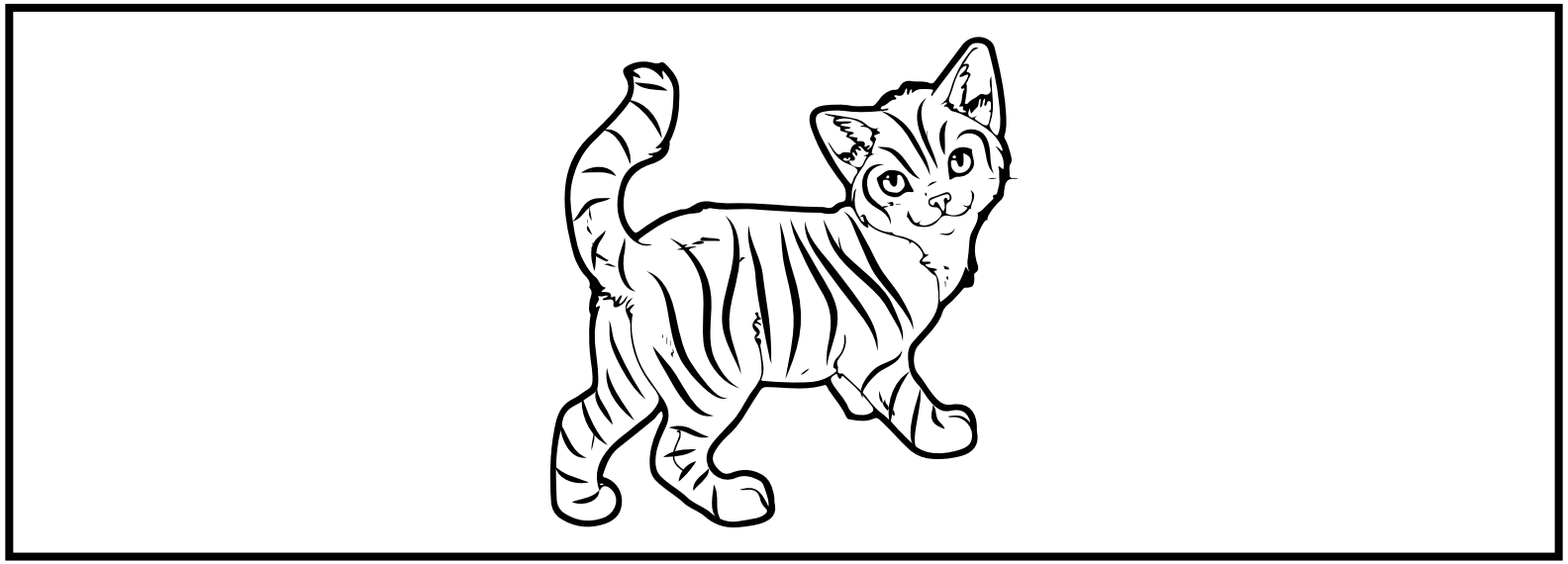

Which are the parents of this kitten?

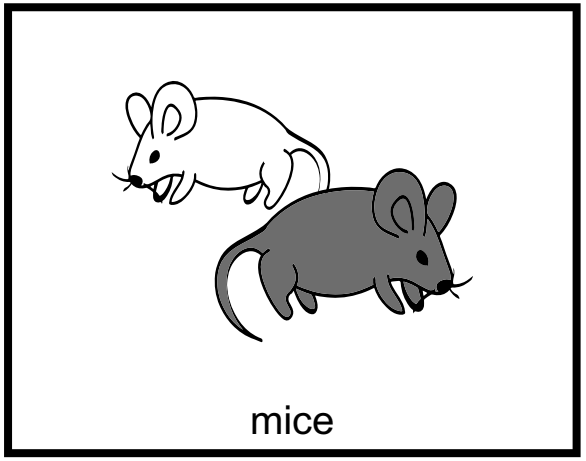

mice

A

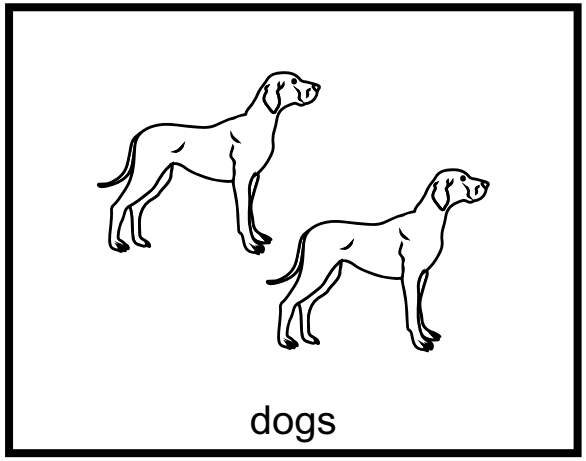

dogs

B

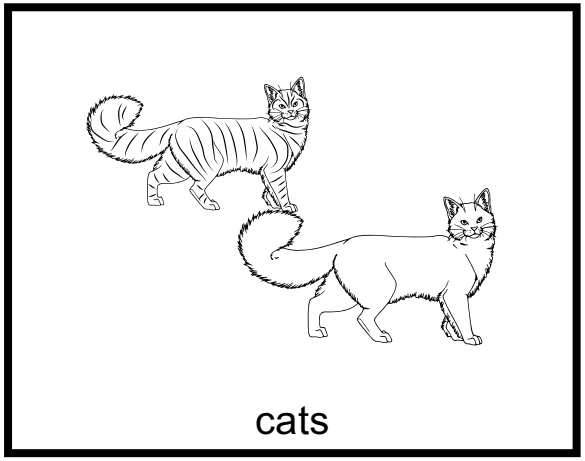

cats

C

VAAPPT11S21006_2

Item 4

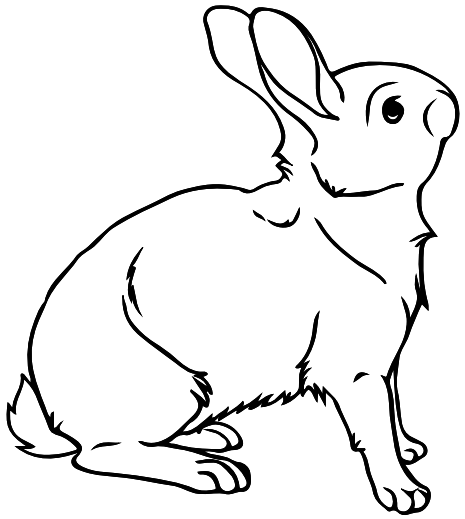

Where does the rabbit get energy to grow?

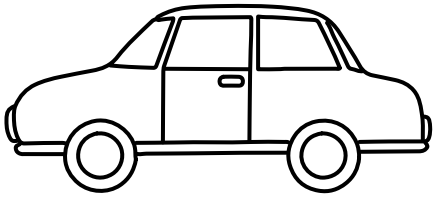

car

A

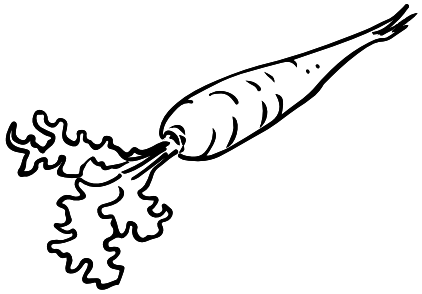

carrot

B

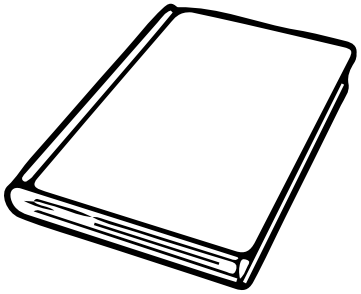

book

C

VAAPPT11S21013_1

Item 5

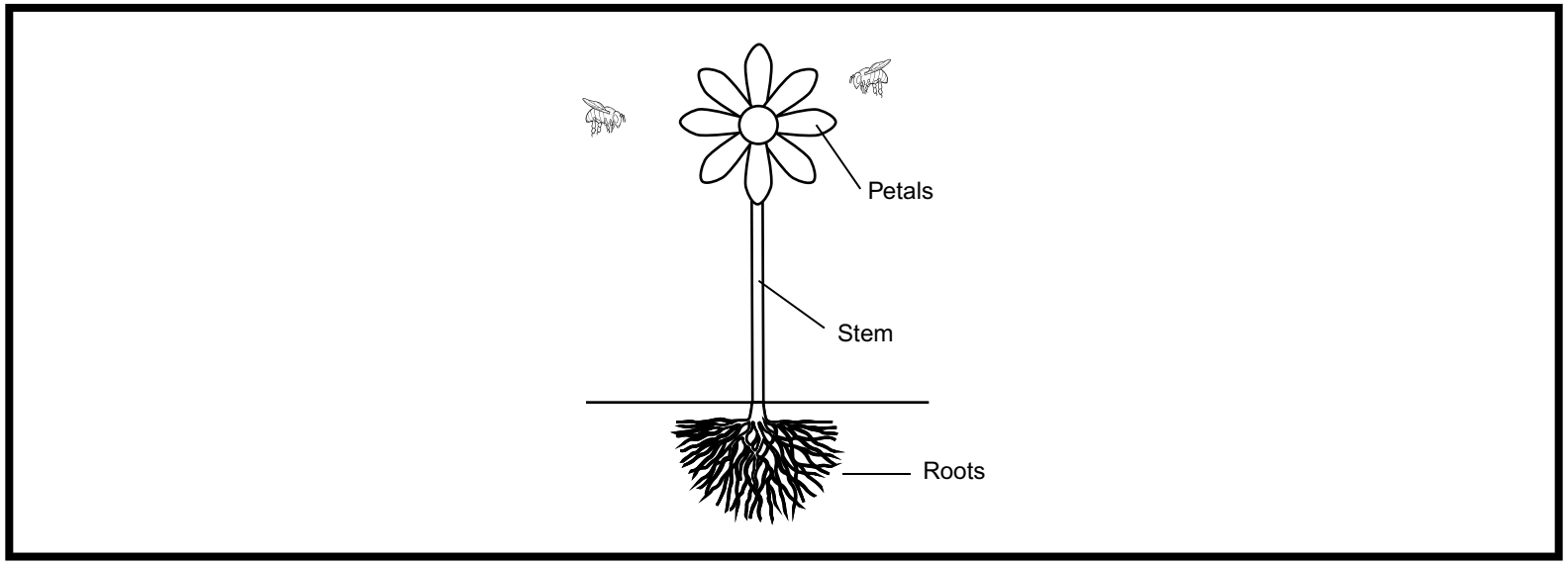

Which part of the flower attracts bees?

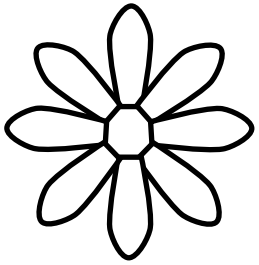

petals

A

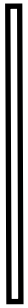

stem

B

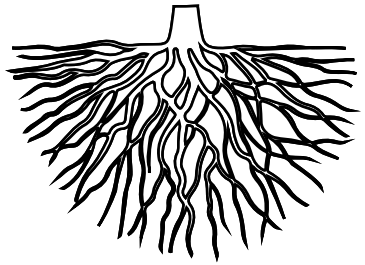

roots

C

VAAPPT11S21008_3

Item 6

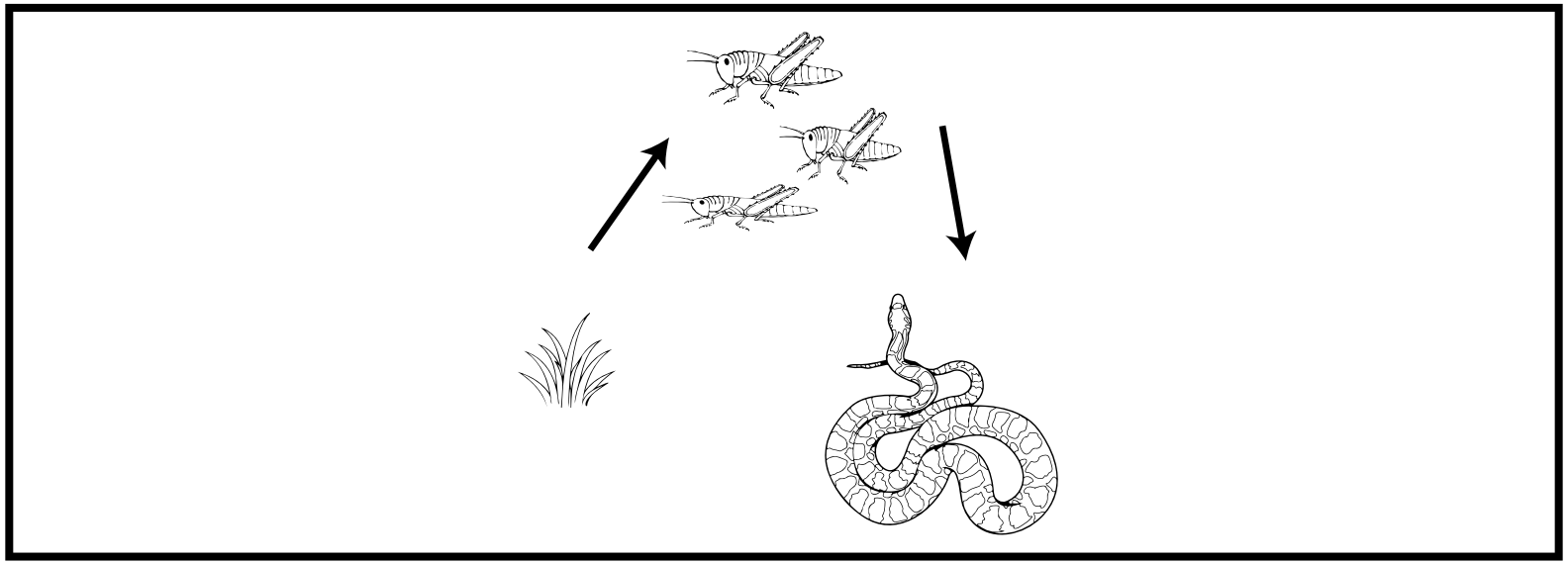

What would happen to the number of grasshoppers if there is no grass?

A	B	C
same	more	fewer

VAAPPT11S21015_2

Item 7

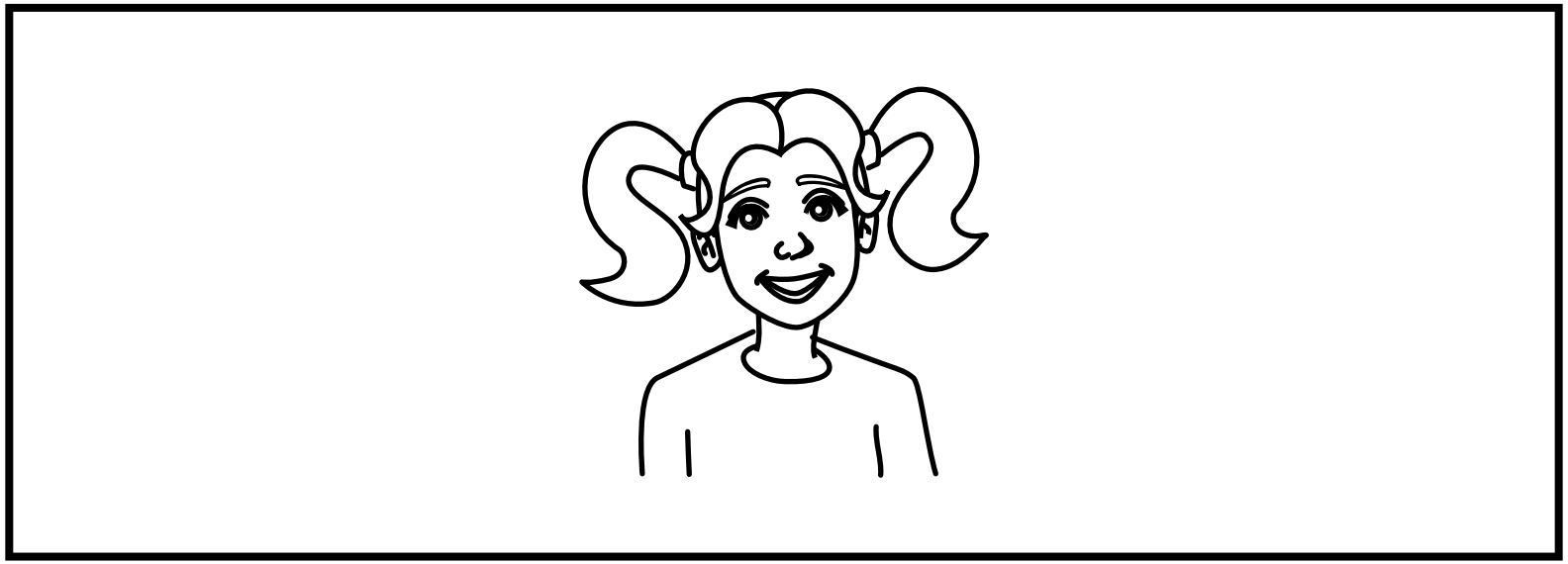

How does the girl get the oxygen she needs to survive?

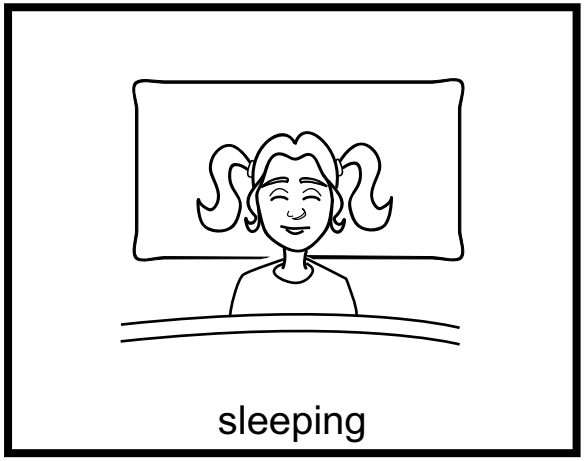

A

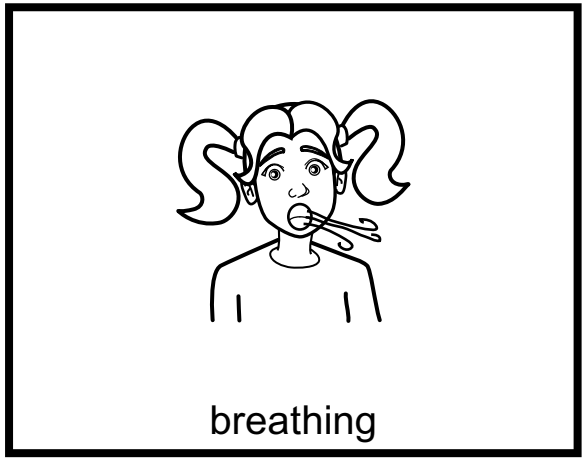

B

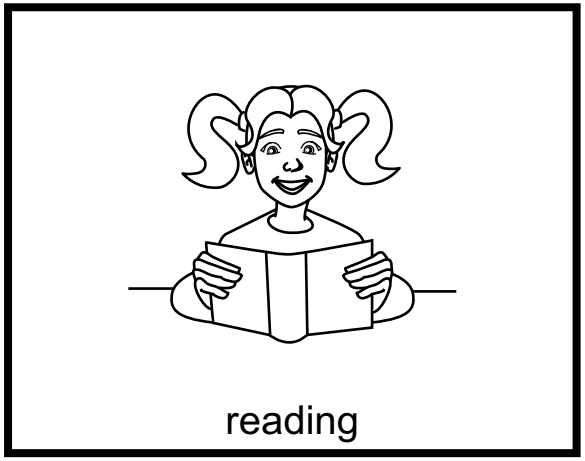

C

VAAPPT11S21016_1

Item 8

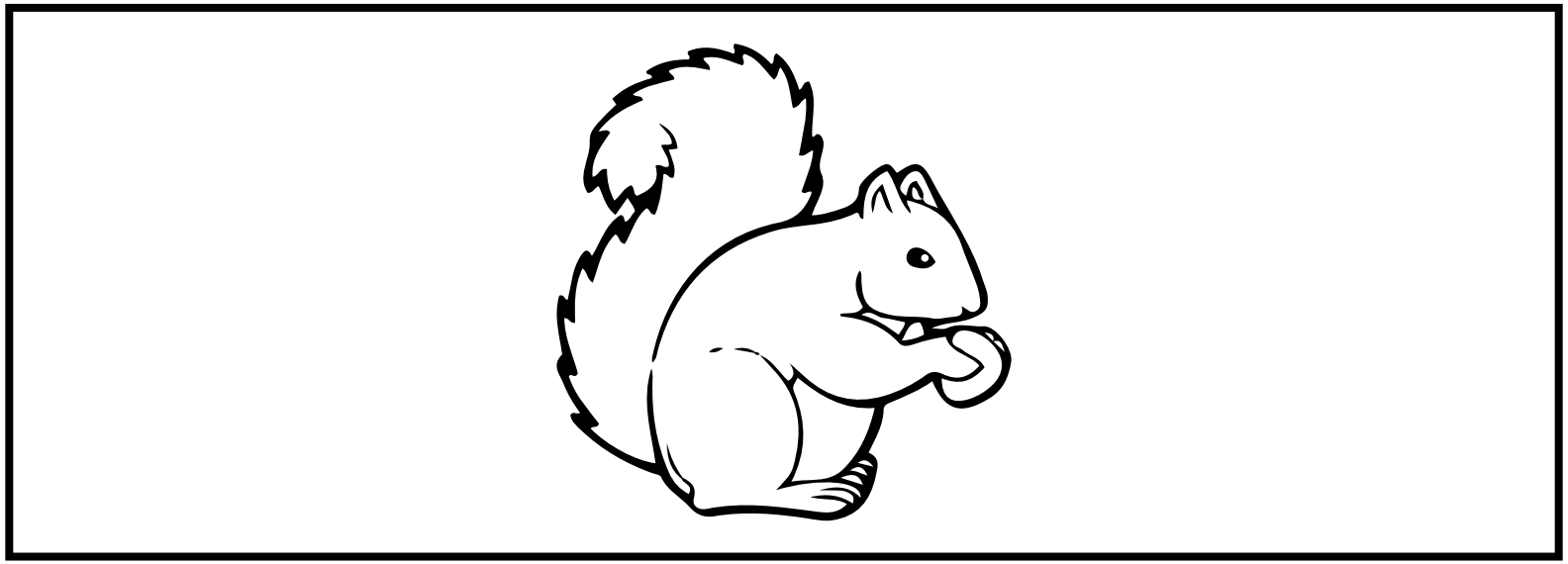

Which animal competes with the squirrel for nuts and other food?

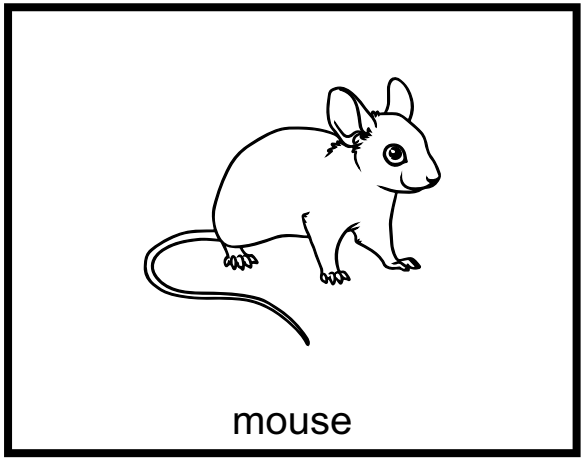

mouse

A

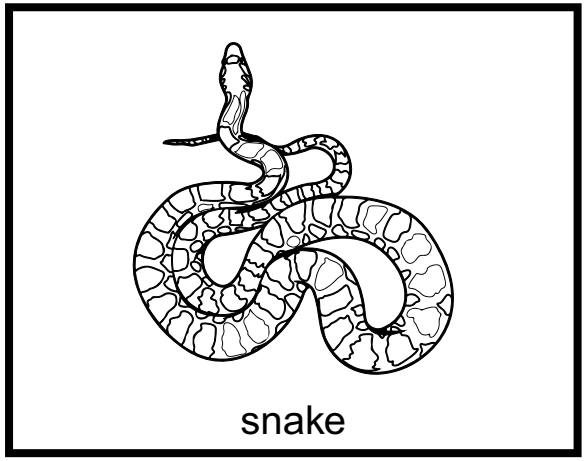

snake

B

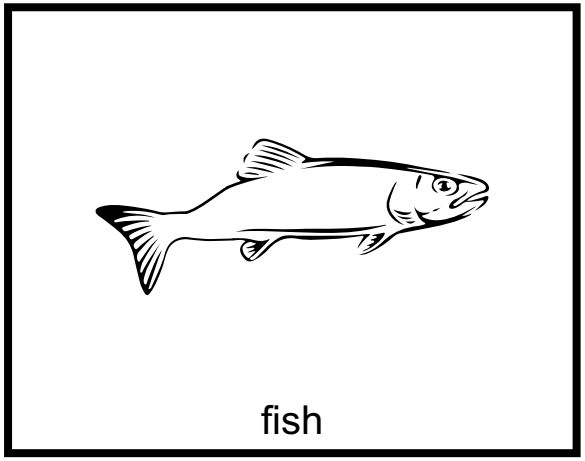

fish

C

VAAPPT11S21017_1

Item 9

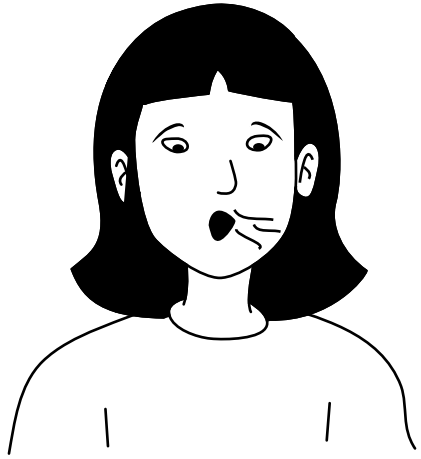

What should Kayla do to feel better and protect others?

A	B	C
stay home and rest	go to school	play outside

VAAPPT11S21003_3

Item 10

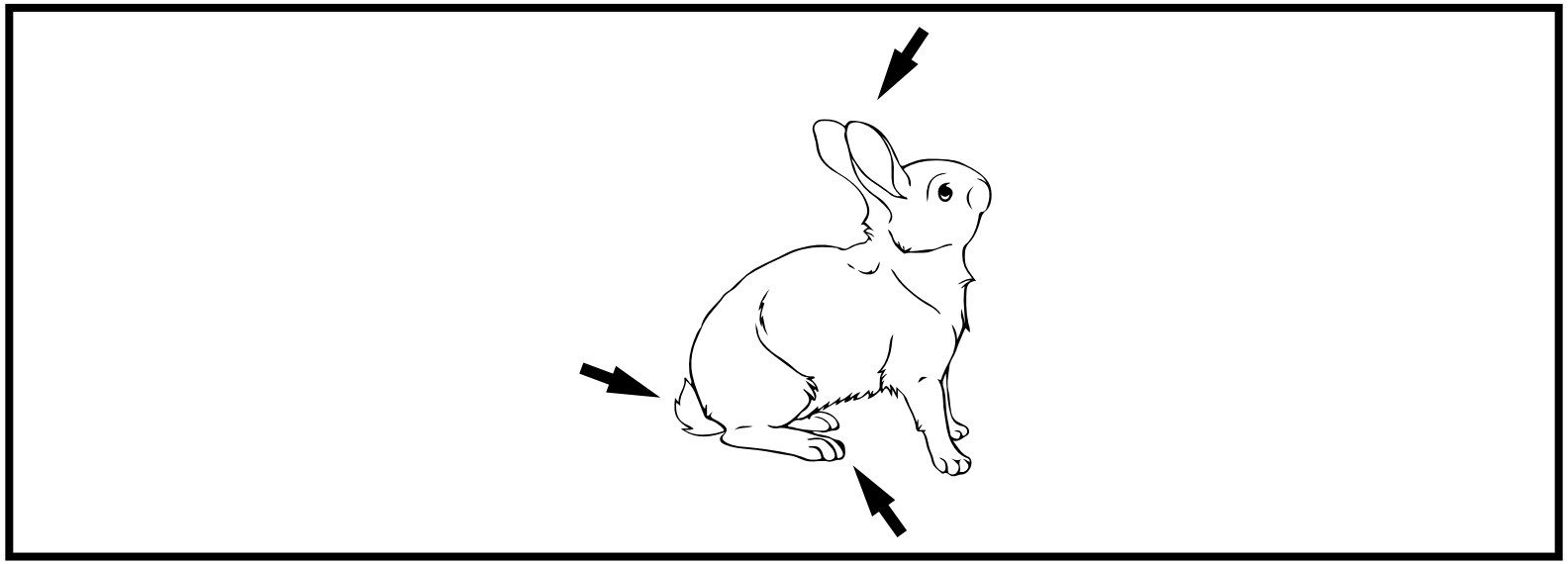

Which trait helps the rabbit hear predators when they come near?

A	B	C
feet	tail	ears

VAAPPT11S21019_3

Item 11

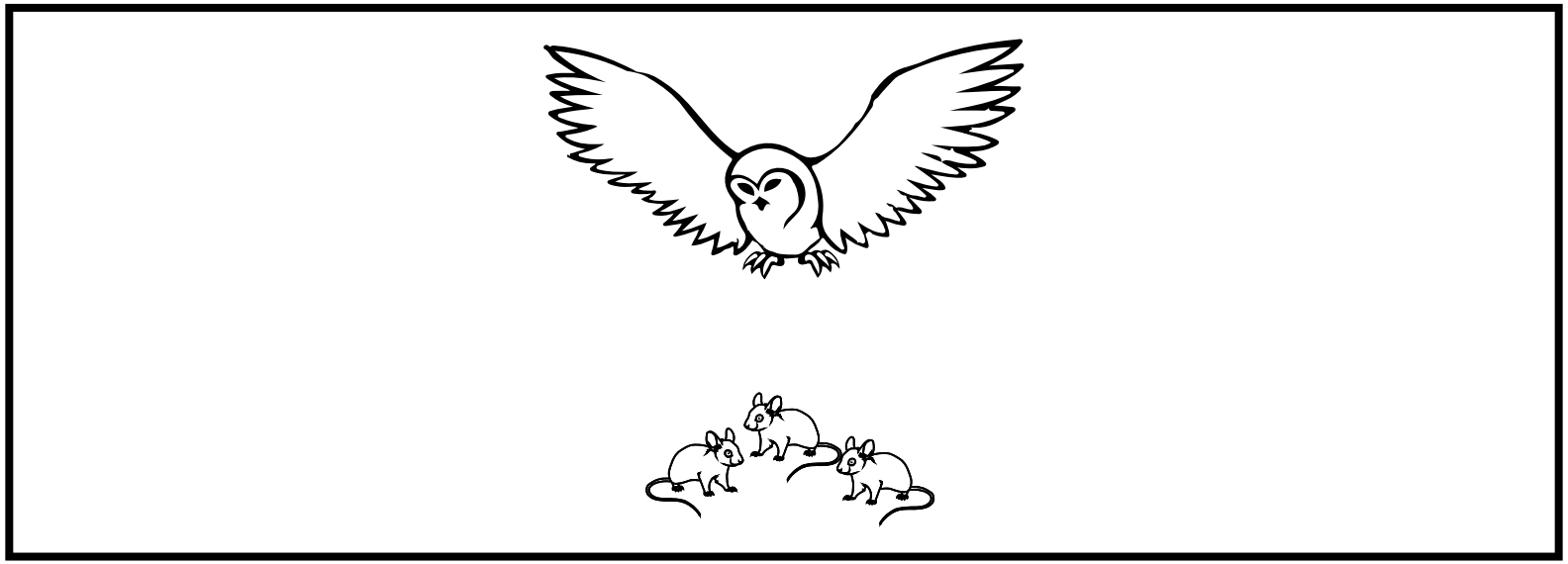

What would happen to the number of mice if there were no owls hunting them?

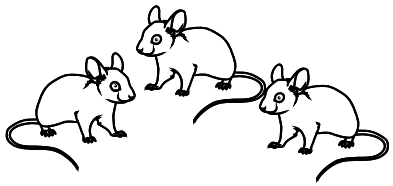

same

A

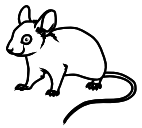

fewer

B

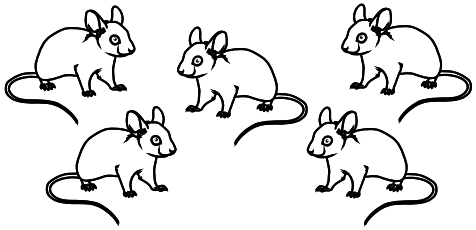

more

C

VAAPPT11S21020_1

Item 12

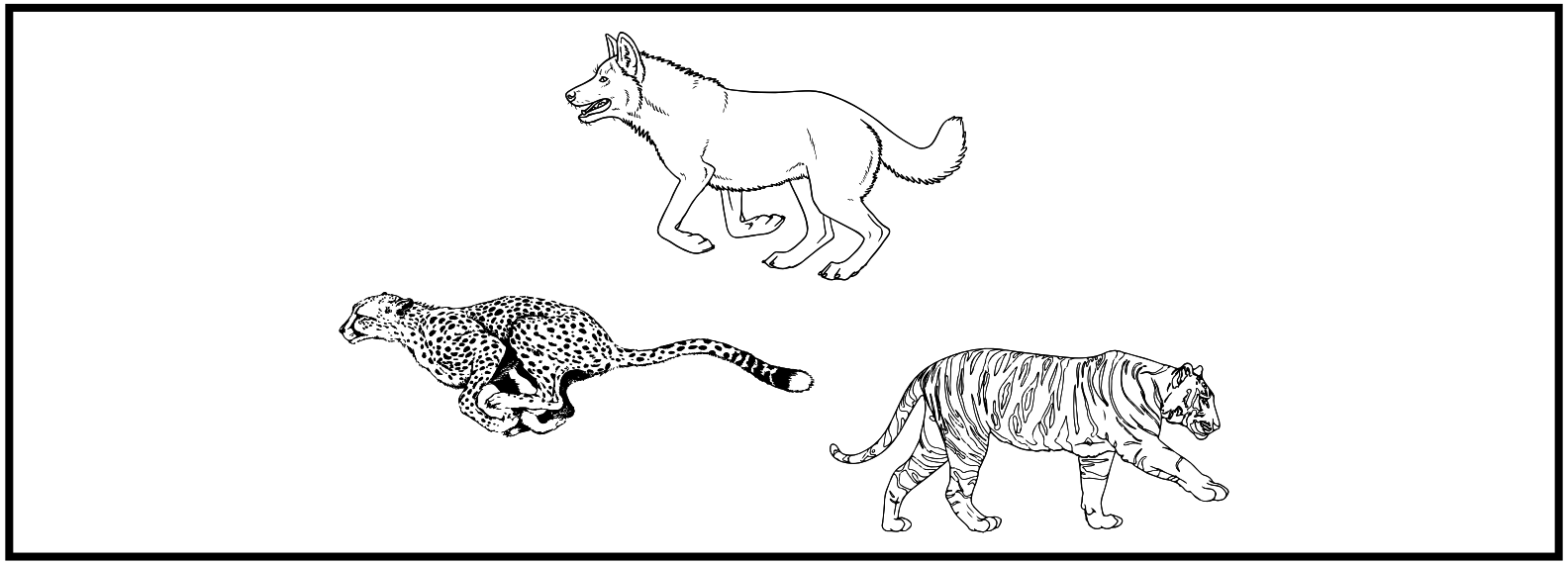

Which trait do these predators share that helps them kill and eat their prey?

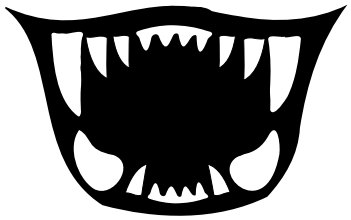

sharp teeth

A

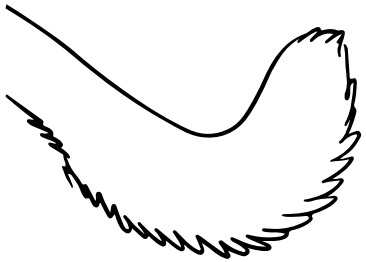

long tails

B

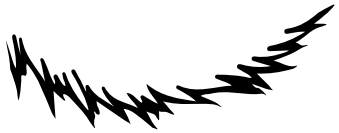

warm fur

C

1144390 1 2 3 4 5 A B C D E Printed in the USA ISD37084