VAAP

Virginia Alternate Assessment Program

Practice Items

Grade 3

Mathematics

Examiner's Copy
and
Student Materials

Virginia Department of Education

Copyright © 2022 by the Commonwealth of Virginia, Virginia Department of Education, P.O. Box 2120, Richmond, Virginia 23218-2120. All rights reserved. Except as permitted by law, this material may not be reproduced or used in any form or by any means, electronic or mechanical, including photocopying or recording, or by any information storage or retrieval system, without written permission from the copyright owner. Send all written requests to the Virginia Department of Education at the above address or by email to: Student_Assessment@doe.virginia.gov.

Printed in the United States of America.

Item 1

Here is an addition problem. (Point to math problem.) 6 plus 8 equals which number? 8, 10, or 14

Option: A	B	C	*Student Response*
8	10	14	

Item 2

Here are 5 pencils. (Point to student materials.) Sam has 5 pencils, but gives one to Hannah. How many pencils does Sam have left? 1, 4, or 5

Option: A	B	C	*Student Response*
1	4	5	

Item 3

Here is a pattern of skip counting by 5's. (Point to pattern.) 5, blank, 15, 20. What number is missing? 15, 10, or 20

Option: A	B	C	*Student Response*
15	10	20	

Item 4

Here are some hats. (Point to student materials.) How many hats are there? 5, 6, or 7

Option: A	B	C	*Student Response*
5	6	7	

Item 5

Here is a multiplication problem. (Point to math problem.) 3 times 2 equals which number? 2, 3, or 6

Option: A	B	C	*Student Response*
2	3	6	

Item 6

Here are 10 ducks. (Point to student materials.) Half of the ten ducks are white. How many of the ducks are white? 2, 5, or 10

Option: A	B	C	*Student Response*
2	5	10	

Item 7

Option:

Here is a number line from 1 to 10. Here are the numbers 1, 3, and 10 on this number line. (Point to the numbers 1, 3, and 10 on the student materials.) Is 3 closer to 1, 10, or the same distance from both? 1, 10, or same

A	*B*	*C*	*Student Response*
1	10	same	

Item 8

Option:

Here are three nickels. (Point to the coins.) How much are three nickels altogether? 5 cents, 15 cents, or 30 cents

A	*B*	*C*	*Student Response*
5 cents	15 cents	30 cents	

Item 9

Option:

Here are three clocks for you to read. (Point to answer options.) Recess starts at ten o'clock. Which clock shows ten o'clock? (Do not read answer choices.) A, B, or C

A	*B*	*C*	*Student Response*
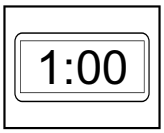	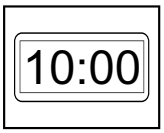	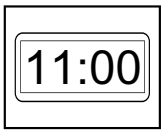	

Item 10

Option:

Here is a shape. (Point to student materials.) This shape has three sides. What shape is this? circle, square, or triangle

A	*B*	*C*	*Student Response*
circle	square	triangle	

Item 11

Option:

Here is a picture graph that shows the number of students who have a pet dog or a pet cat. (Point to student materials.) Which pet do more students have? Dogs, Cats, or Neither

A	*B*	*C*	*Student Response*
Dogs	Cats	Neither	

Item 12

Option:

Here is a square and a unit square. (Point to student materials.) How many unit squares are in the square? 3, 6, or 9

A	*B*	*C*	*Student Response*
3	6	9	

Item 13

Here are two numbers 5 and 10. (Point to student materials.) Is 5 smaller, larger, or the same as 10? smaller, larger, or same

Option: *A*	*B*	*C*	*Student Response*
smaller	larger	same	

Item 1

$6 + 8 = \underline{\quad ? \quad}$

8	10	14
A	**B**	**C**

Item 2

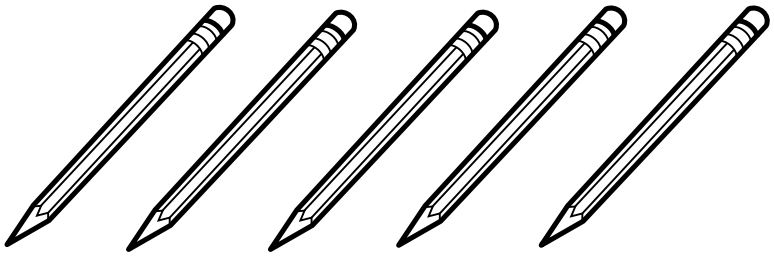

5 - 1 = ____

Sam has 5 pencils, but gives one to Hannah. How many pencils does Sam have left?

A	B	C
1	4	5

Item 3

5, __, 15, 20

What number is missing?

A	B	C
15	10	20

Item 4

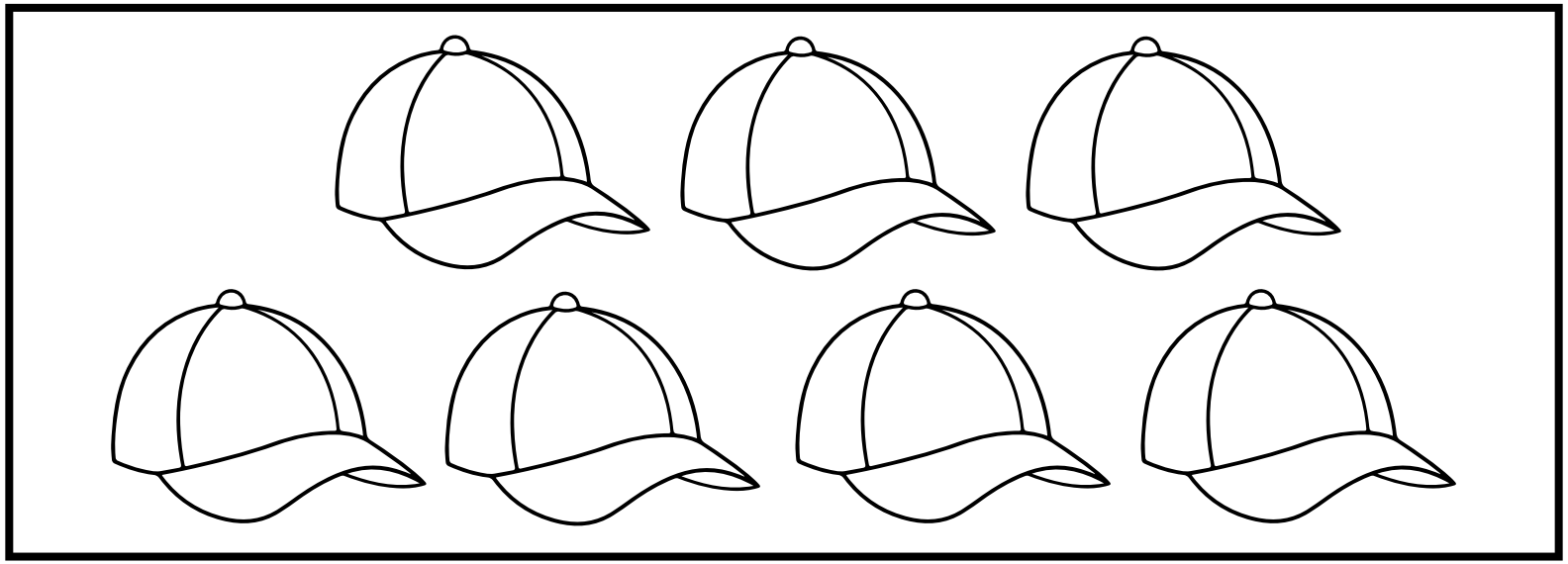

How many hats are there?

A	B	C
5	6	7

Item 5

$3 \times 2 =$ __?__

A	B	C
2	3	6

Item 6

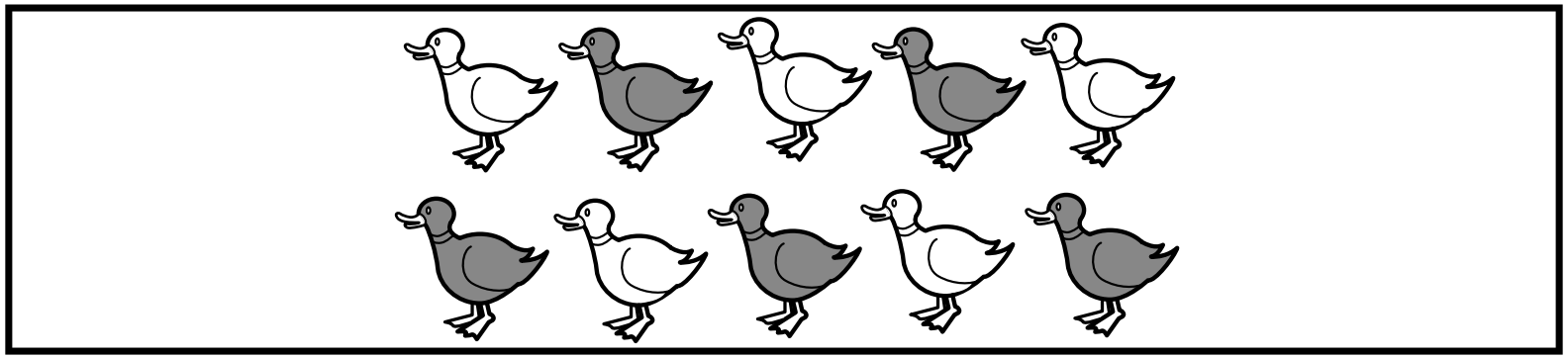

Half of the ten ducks are white.

How many of the ducks are white?

A	B	C
2	5	10

Item 7

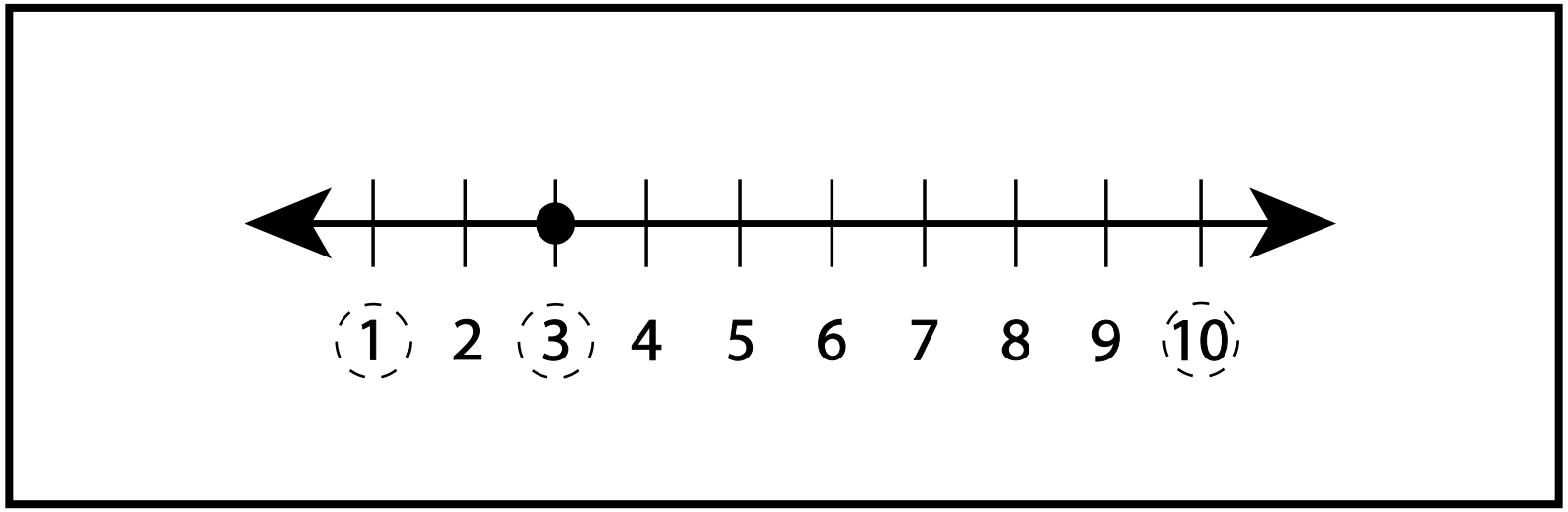

Is 3 closer to 1, 10, or the same distance from both?

A	B	C
1	10	same

Item 8

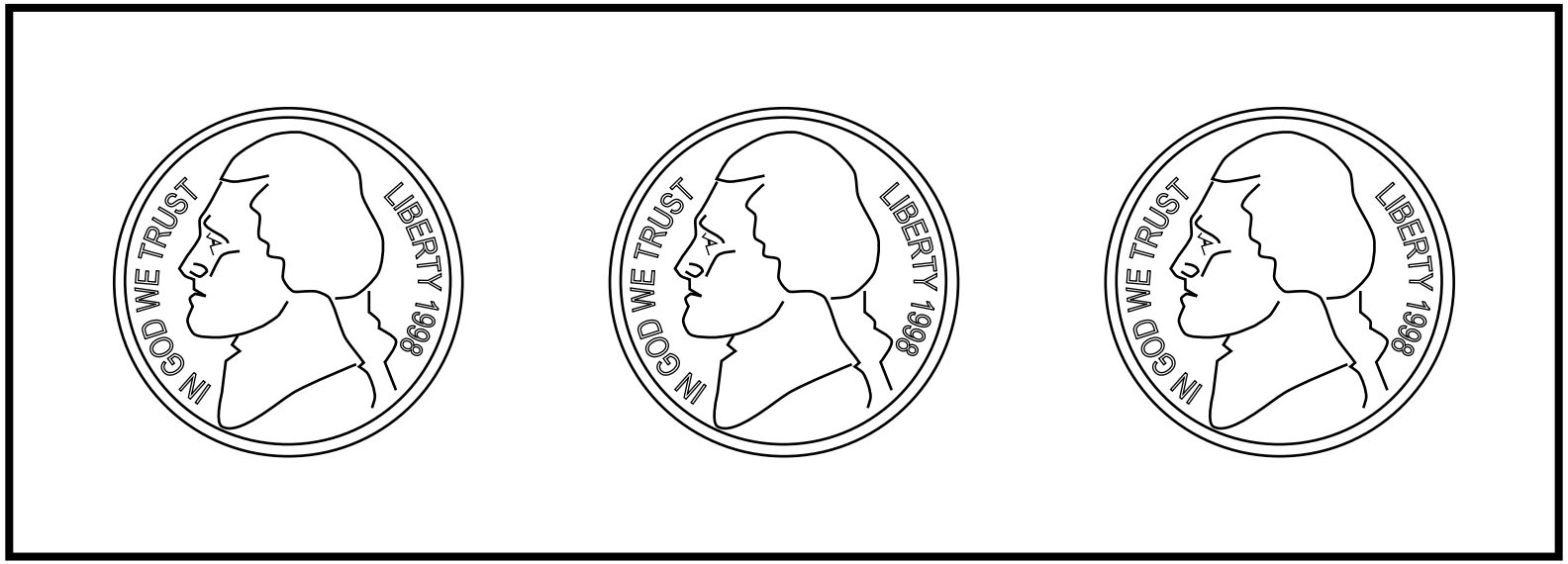

How much are three nickels altogether?

A	B	C
5 cents	15 cents	30 cents

Item 9

Recess starts at ten o’clock. Which clock shows ten o’clock?

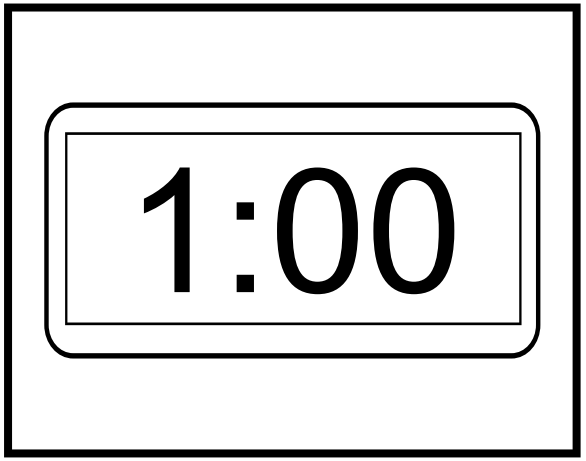

A

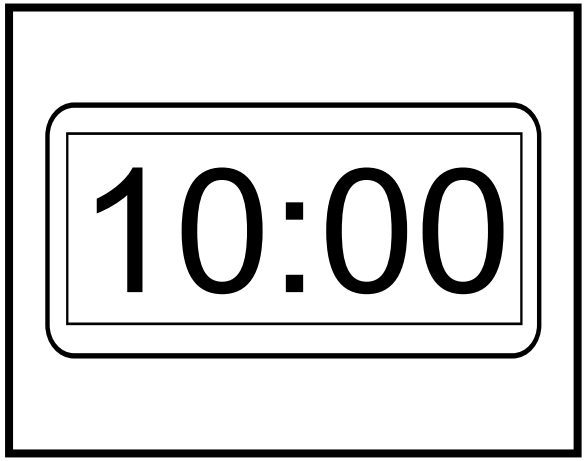

B

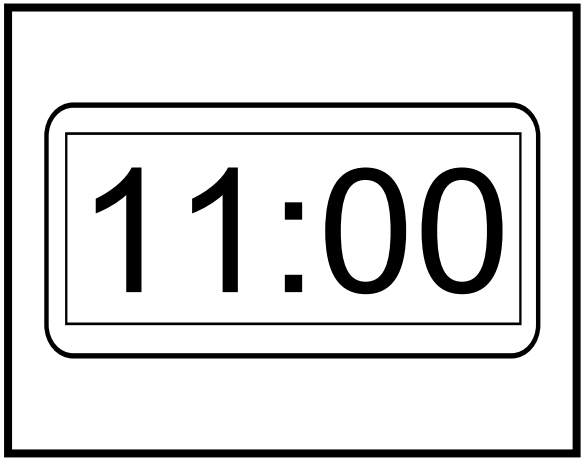

C

Item 10

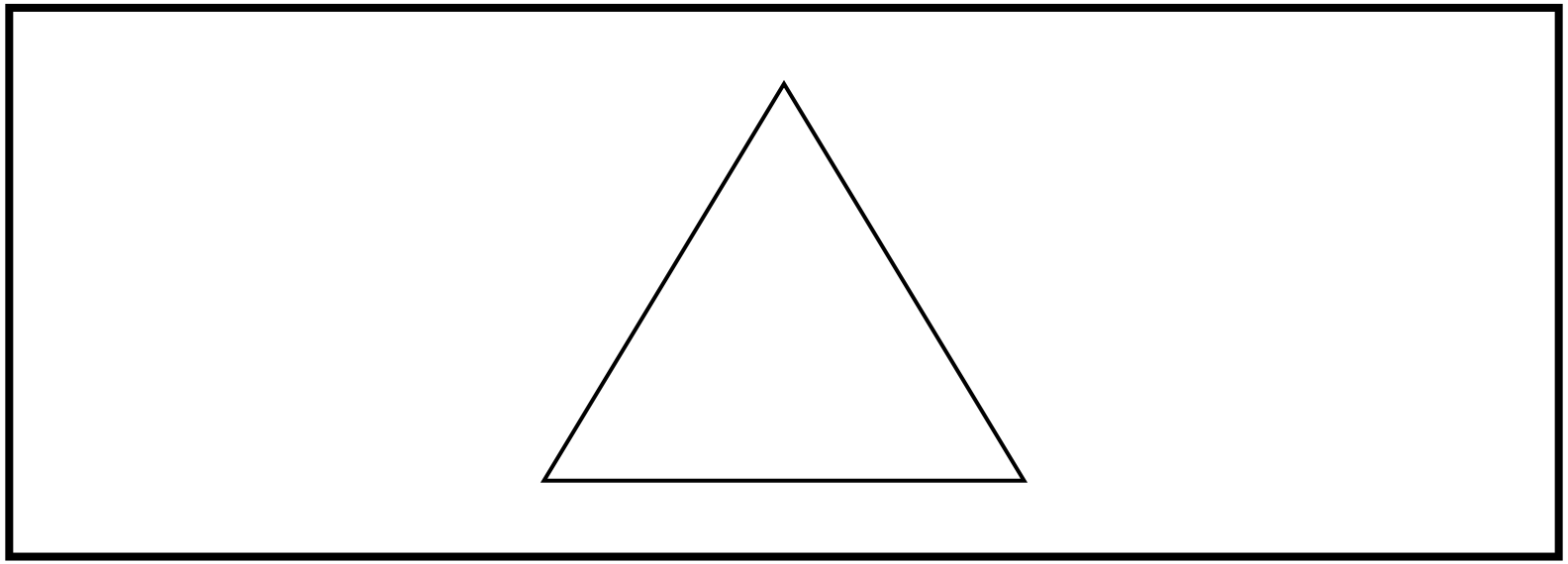

This shape has three sides. What shape is this?

A	B	C
circle	square	triangle

Item 11

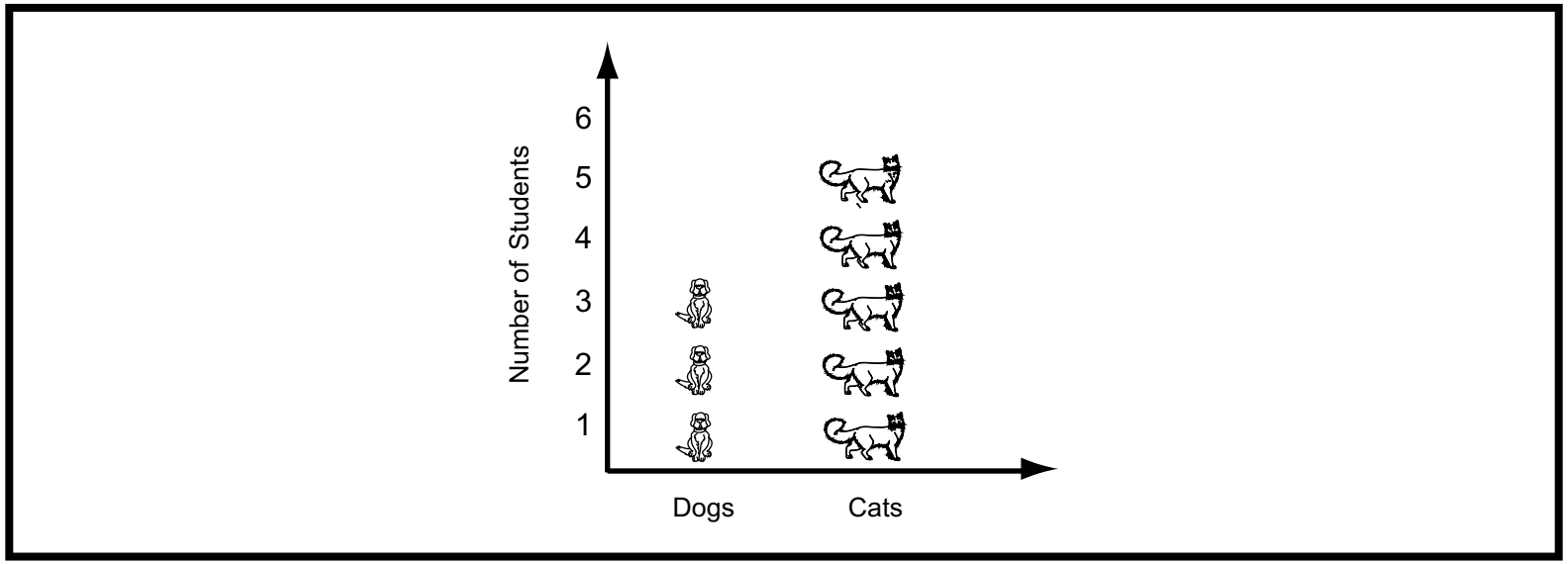

Which pet do more students have?

Dogs	Cats	Neither
A	**B**	**C**

Item 12

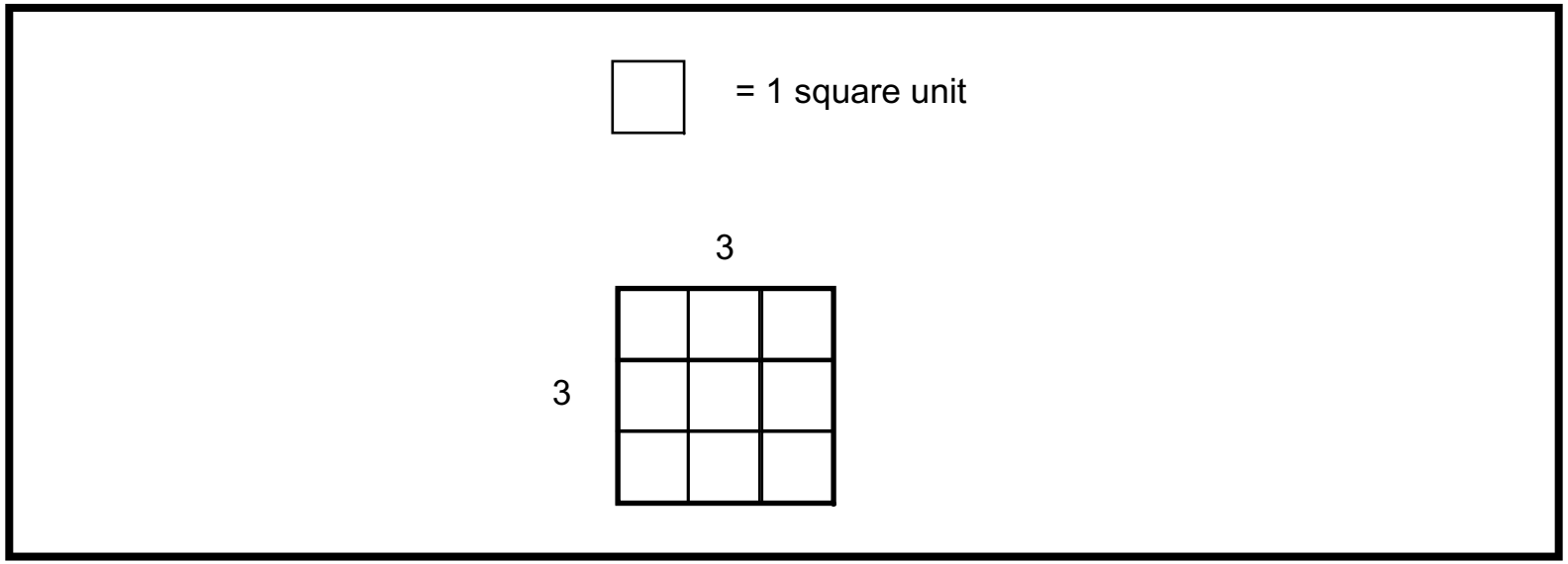

How many unit squares are in the square?

A	B	C
3	6	9

Item 13

5 10

Is 5 smaller, larger, or the same as 10?

smaller	larger	same
A	**B**	**C**

1144374 1 2 3 4 5 A B C D E Printed in the USA ISD37084